Learning Objective: To know 2D shapes and their properties

Look at the table below. Fill in the missing answers. One has been done for you.

2D shapes	Number of sides	Number of corners
Circle 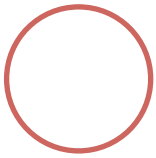	1	
Triangle 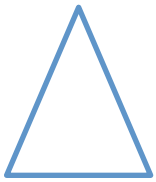		
Square 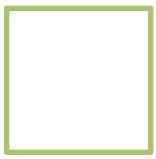		
Rectangle 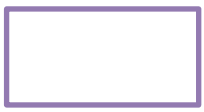		
Pentagon 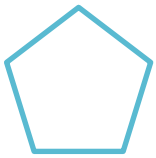		