**Learning Objective: To know 2D shapes and their properties**

Look at the table below. Fill in the missing answers. One has been done for you.

| 2D shapes | Number of sides | Number of corners | Number of right angles | Number of lines of symmetry |
|---|---|---|---|---|
| Circle 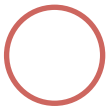 | 1 | | | |
| Triangle 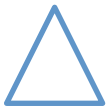 | | | | |
| Square 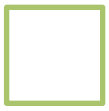 | | | | |
| Rectangle 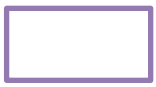 | | | | |
| Pentagon 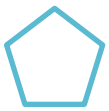 | | | | |
| Hexagon 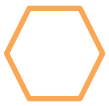 | | | | |
| Heptagon 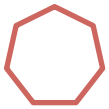 | | | | |
| Octagon 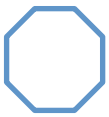 | | | | |