Learning Objective: To know 2D shapes and their properties

Look at the table below. Fill in the missing answers. One has been done for you.

2D shapes	Number of sides	Number of corners	Number of right angles
Circle 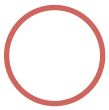	1		
Triangle 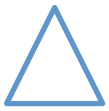			
Square 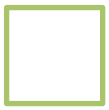			
Rectangle 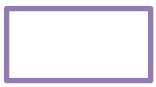			
Pentagon 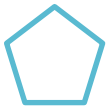			
Hexagon 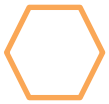			
Heptagon 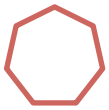			
Octagon 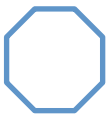			